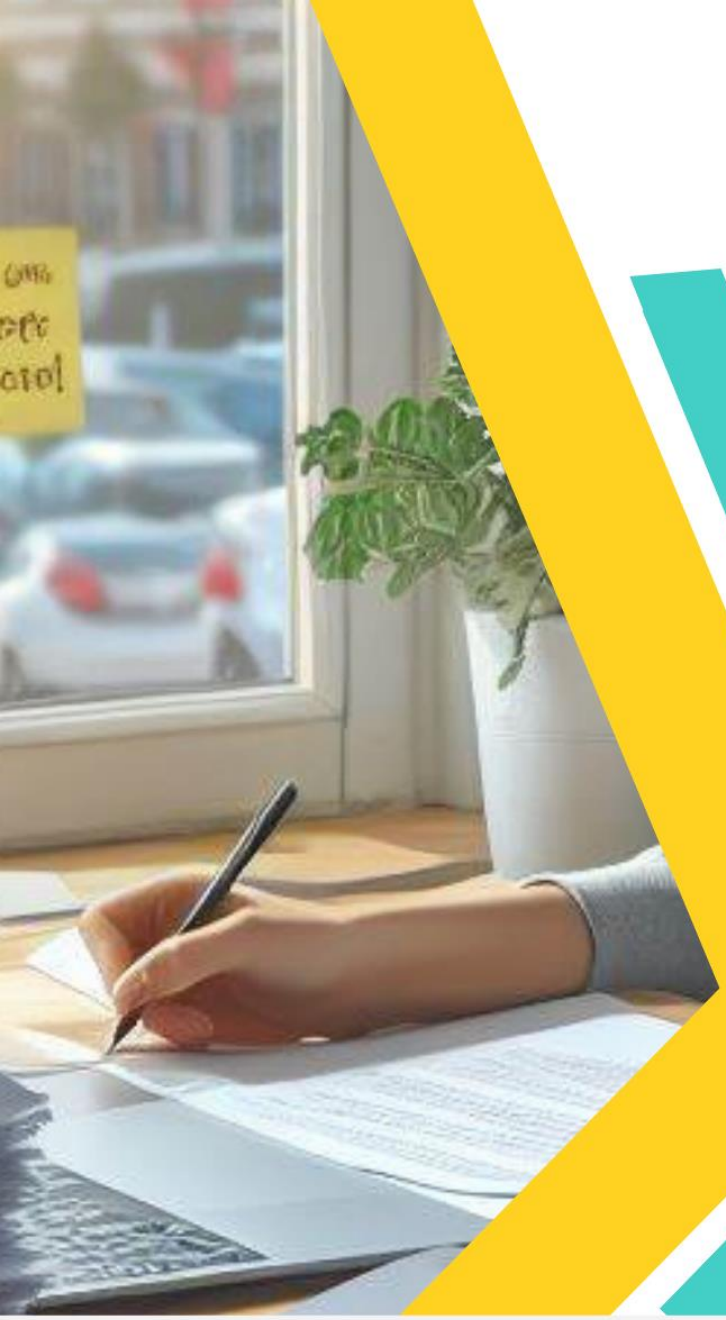

UNICUS OLYMPIADS

#UnicusIsUnique

Sample Paper

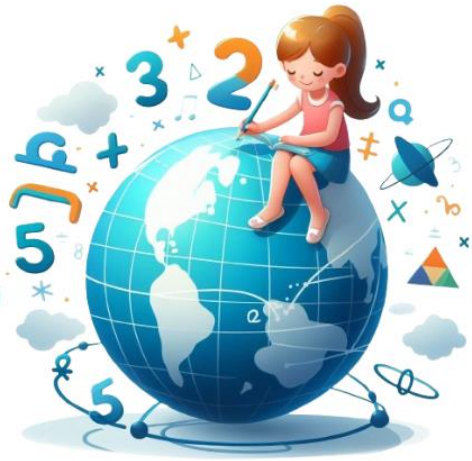

Class 3

Unicus General Knowledge Olympiad (UGKO)

Time: 60 minutes

Pattern and Marking Scheme			
Section	**Total Questions**	**Marks per Question**	**Total Marks**
Classic Section	30	1	30
Scholar Section	10	2	20
Grand Total	**40**		**50**

Classic Section (Each Question is of 1 Mark)

1. Ryan watched a movie about a boy wizard with a lightning scar. Which movie is it?

a. Harry Potter
b. The Jungle Book
c. Aladdin
d. Frozen

---

2. Identify this famous landmark of India which is made up of white marble.

a. 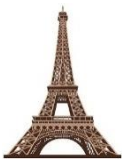
b. 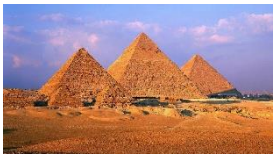
c. 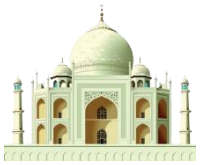
d. 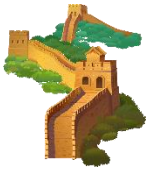

3.

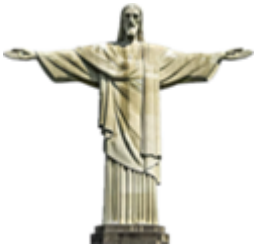

Identify the location of this famous Christ the Redeemer statue.

a. Argentina
b. Chile
c. Mexico
d. Brazil

---

4. Arrange the steps of a plant's growth:

A. Seed is planted
B. Sprout grows
C. Flowers bloom
D. Fruits grow

a. A-B-D-C
b. A-C-B-D
c. A-B-C-D
d. D-B-C-A

5.

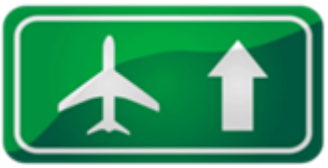

What does this airplane symbol on a sign mean?

a. Train station nearby
b. Parking area
c. No airplanes allowed
d. Airport ahead

---

6. Which rainforest is the largest in the world?

a. Congo rainforest
b. Sundarbans
c. Daintree rainforest
d. Amazon rainforest

---

7. Fill in the blank:
Calligraphy is the art of beautiful _____.

a. drawing
b. singing
c. dancing
d. writing

---

8. Fill in the blank:
A telescope is used to _____.

a. measure weight
b. heat food
c. see planets and stars
d. measure earthquake

---

9. Match the Following:

	Column I		**Column II**
1.	Smoke Alarm	A.	Detects smoke
2.	Seat Belt	B.	Keeps passengers safe
3.	First Aid Kit	C.	Helps treat wounds

a. 1-B, 2-C, 3-A
b. 1-A, 2-B, 3-C
c. 1-C, 2-A, 3-B
d. 1-A, 2-C, 3-B

---

10. Before clocks were invented, people used this object to tell the time using the sun. What is it?

a. 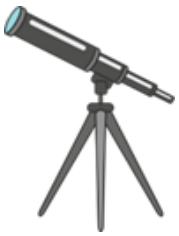

b. 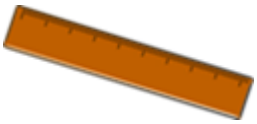

c. 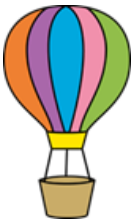

d. 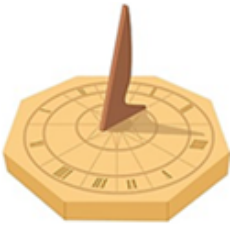

---

11. Fill in the blank:
The _____ is the smallest mammal in the world, weighing less than a teaspoon of sugar.

a. kitti's hog-nosed bat
b. pygmy mouse
c. bumblebee bat
d. tiny squirrel

---

12. Fill in the blank:
_____ are large groups of mountains connected together.

a. Valleys
b. Cliffs
c. Rivers
d. Ranges

---

13. Which continent is the smallest by land area?

a. 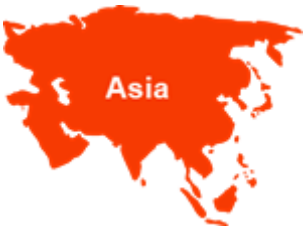

b. 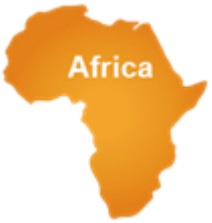

c. 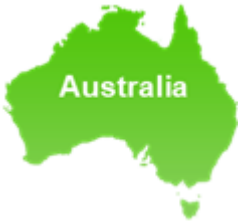

d. 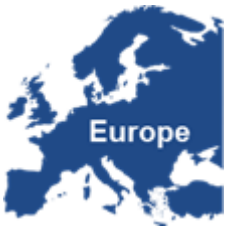

---

14. Archery involves hitting a target using what piece of equipment?

a. 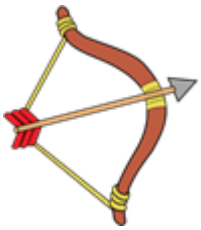

b. 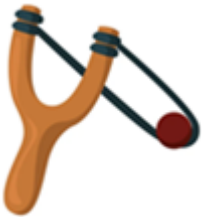

c. 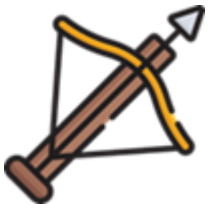

d. 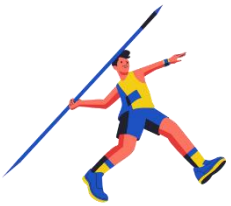

---

15. What comes out of a volcano during an eruption?

a. Water
b. Lava
c. Ice
d. Sand

16.

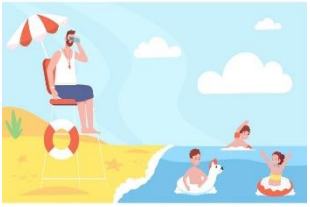

What is a lifeguard's job at the beach?

a. Build sandcastles
b. Help people stay safe in water
c. Find lost things
d. Selling food items

---

17. Maya's family cancels their trip because of heavy fog. Why is fog dangerous for travel?

a. It makes roads slippery
b. It blocks clear visibility
c. It damages car engines
d. It delays clocks

---

18. Look at the image of a road sign. Which sign means "No Entry"?

a. 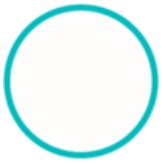

b. 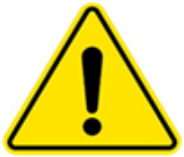

c. 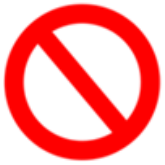

d. 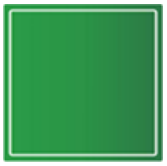

---

19. Which item should NOT be put in a recycling bin?

a. 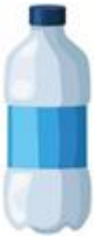

b. 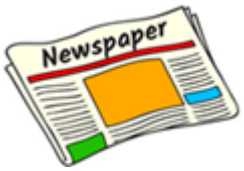

c. 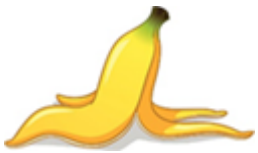

d. 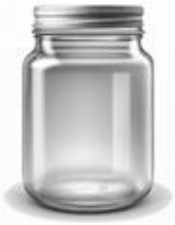

20.

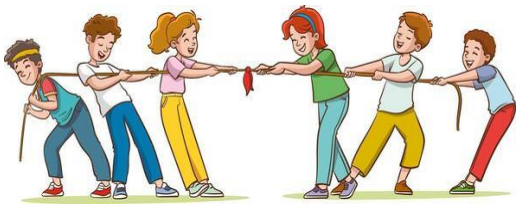

What is the primary goal in the given game displayed on the image?

a. Pull the rope
b. Push the rope
c. Balance the rope
d. Spin the rope

---

21. Max heard an instrument with black and white keys making beautiful music. What was it?

a. 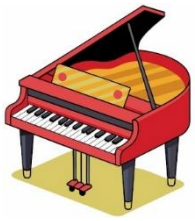

b. 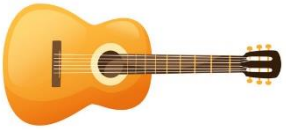

c. 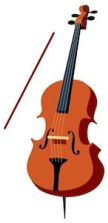

d. 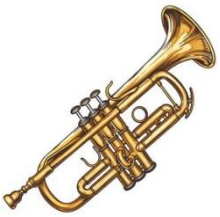

---

22. In a relay race, what is passed between teammates?

a. 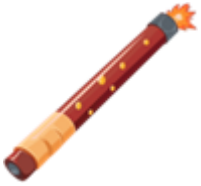

b. 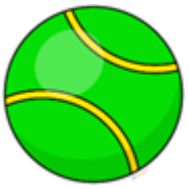

c. 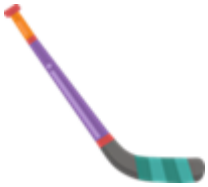

d. 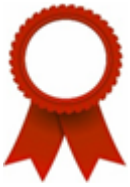

23.

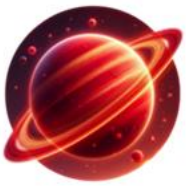

Which planet is the hottest in our solar system?

a. Earth
b. Mercury
c. Venus
d. Mars

---

24. In rugby, what is the shape of the ball?

a. Oval
b. Round
c. Square
d. Hexagon

---

25. Who coordinates safe landing of plane?

a. Flight traffic controller
b. Flight Attendant
c. Airport security staff
d. Pilot

---

26. Match these famous towers to their cities:

	Column I		**Column II**
1.	CN Tower	A.	New York
2.	Empire State	B.	London
3.	Big Ben	C.	Toronto

a. 1-A ,2-B, 3-C
b. 1-C, 2-A, 3-B
c. 1-A, 2-C, 3-B
d. 1-C, 2-B, 3-A

---

27. Which cricketer is famously known as "Master Blaster"?

a. 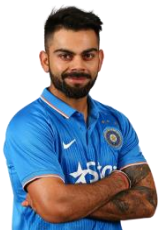

b. 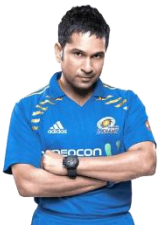

c. 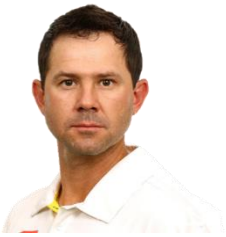

d. 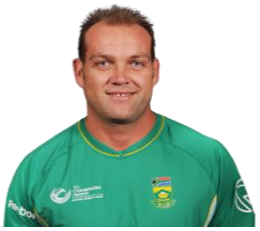

28.

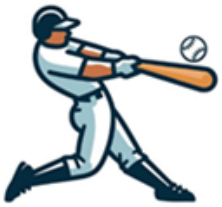

What is a "home run" in this sport as shown in the image?

a. running all bases
b. hitting the ball
c. scoring a point
d. catching the ball

---

29. What should you do if your clothes catch fire?

a. Run around fast
b. Drop and roll on the ground
c. Stand still and call for help
d. Cover yourself with a towel

---

30. Identify this animal which can grow back its lost tail if a predator catches it.

a. 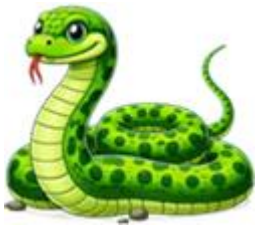

b. 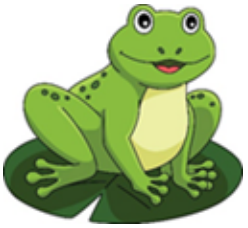

c. 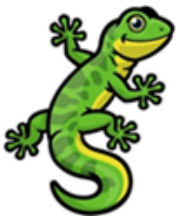

d. 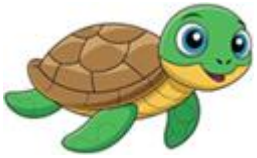

Scholar Section (Each Question is of 2 Marks)

31. Ethan is travelling to the largest desert in the world. Which desert is he visiting?

a. Sahara Desert
b. Gobi Desert
c. Arctic Desert
d. Kalahari Desert

---

32. Who ensures that new building has the safest fire prevention systems?

a. A firefighter
b. A scientist
c. An architect
d. A fire safety engineer

---

33. Fill in the blank:
The _____ has a tongue so long that it can reach deep into flowers for nectar.

a. Parrot
b. Robin
c. Woodpecker
d. Hummingbird

---

34. Match these modern architectural marvels to their cities:

	Column I		**Column II**
1.	Burj Khalifa	A.	Singapore
2.	Marina Bay Sands	B.	Sydney
3.	Sydney Opera House	C.	Dubai

a. 1-A, 2-B, 3-C
b. 1-C, 2-A, 3-B
c. 1-A, 2-C, 3-B
d. 1-C, 2-B, 3-A

35.

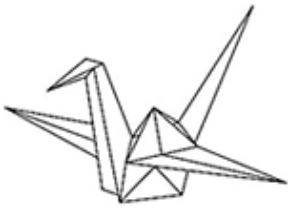

Fill in the blank:
The below mentioned image represents the Japanese art of paper folding, it is called _____.

a. embroidery
b. calligraphy
c. origami
d. sculpting

36.

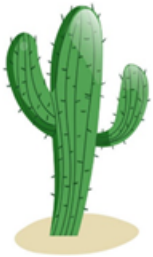

Why does this plant have spines instead of leaves?

a. To scare away animals
b. To save water
c. To keep other plants away
d. Because leaves would make it look silly

37.

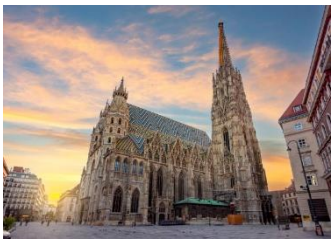

Identify this famous monument in Vienna.

a. St. Stephen's Cathedral
b. Belvedere palace
c. Hofburg
d. Mozart statue

---

38. Match the following dishes with their countries of origin:
1. Sushi
2. Tacos
3. Pizza

a. 1-Japan, 2-Mexico, 3-Italy
b. 1-Italy, 2-Japan, 3-Mexico
c. 1-Italy, 2-Japan, 3-Mexico
d. 1-Mexico, 2-Italy, 3-Japan

---

39. What is the colour of the belt for beginners in judo?

a. Black
b. White
c. Yellow
d. Green

40.

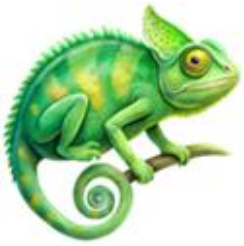

The animal displayed on the image changes colour, what is/are the reason?

a. To hide from predators
b. To regulate their body temperature
c. To communicate with other chameleons
d. All of the above

Answer Key

1.	a	2.	c	3.	d	4.	c	5.	d	6.	d	7.	d
8.	c	9.	b	10.	d	11.	c	12.	d	13.	c	14.	a
15.	b	16.	b	17.	b	18.	c	19.	c	20.	a	21.	a
22.	a	23.	c	24.	a	25.	a	26.	b	27.	b	28.	a
29.	b	30.	c	31.	a	32.	d	33.	d	34.	b	35.	c
36.	b	37.	a	38.	a	39.	b	40.	d				